Undersøg areal og volumen, niveau 1

1:	4x3	= 12
2:	5x8	= 40
3:	6x4	= 24
4:	3x7	= 21
5:	2x9	= 18
6:	7x7	= 49
7:	9x3	= 27
8:	8x10	= 80
9:	6x2	= 12
10:	7x8	= 56
11:	4x5	= 20
12:	5x3	= 15
13:	4x10	= 40
14:	2x3	= 6
15:	5x5	= 25
16:	9x4	= 36
17:	5x10	= 50
18:	3x3	= 9
19:	6x5	= 30
20:	7x5	= 35

Nummer 1

Nummer 2

Nummer 3

Nummer 4

Nummer 5

Nummer 6

Nummer 7

Nummer 8

Nummer 9

Nummer 10

Nummer 11

Nummer 12

Nummer 13

Nummer 14

Nummer 15

Nummer 16

Nummer 17

Nummer 18

Nummer 19

Nummer 20